UNIDAD 11: EL ENROQUE

1.- ¿Qué enroque o enroques son posibles en cada diagrama?

Ejercicio 1

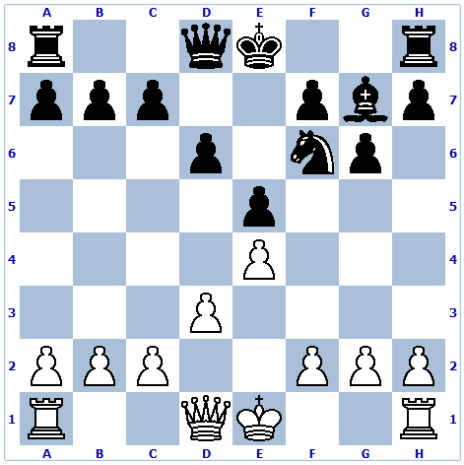

Ejercicio 2

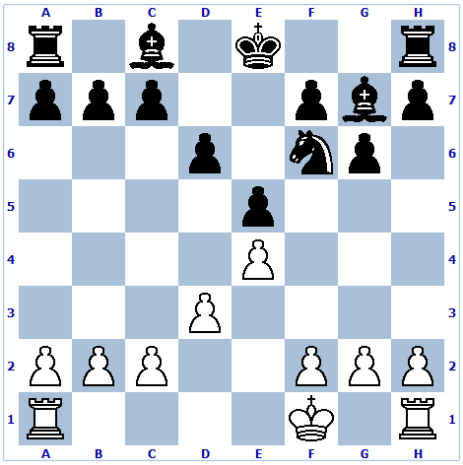

Ejercicio 3

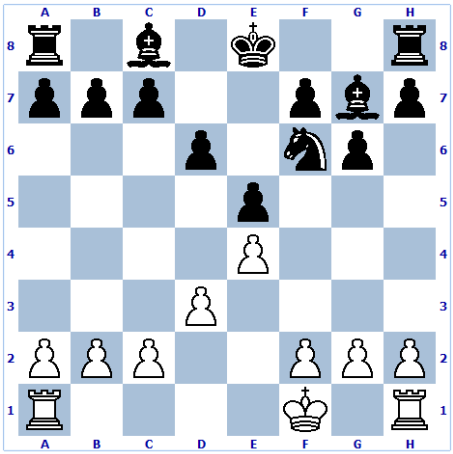

Ejercicio 4

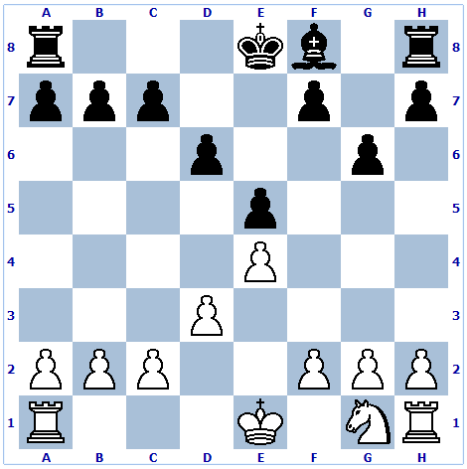

Ejercicio 5

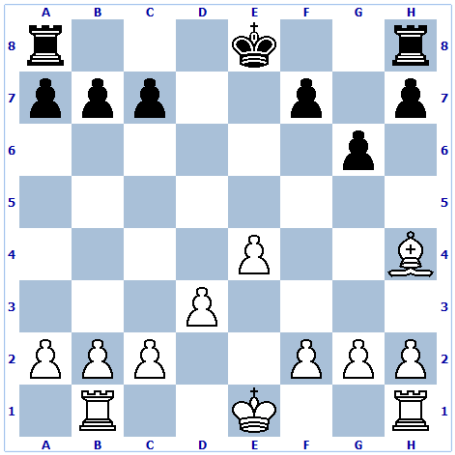

Ejercicio 6

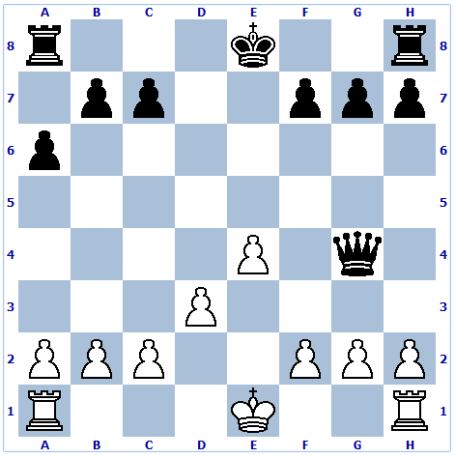

Ejercicio 7

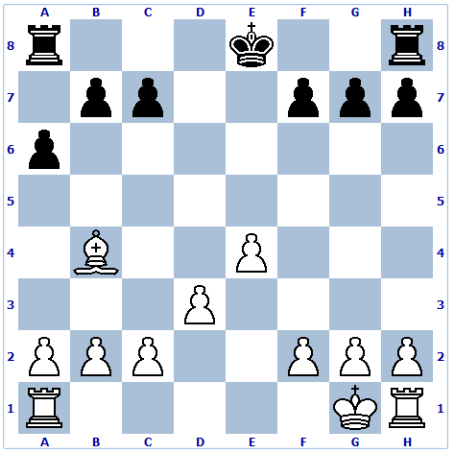

Ejercicio 8

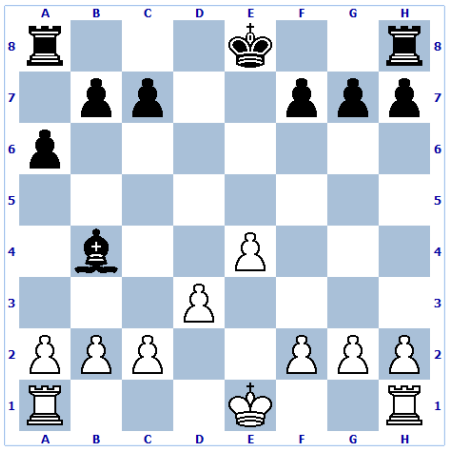

Ejercicio 9

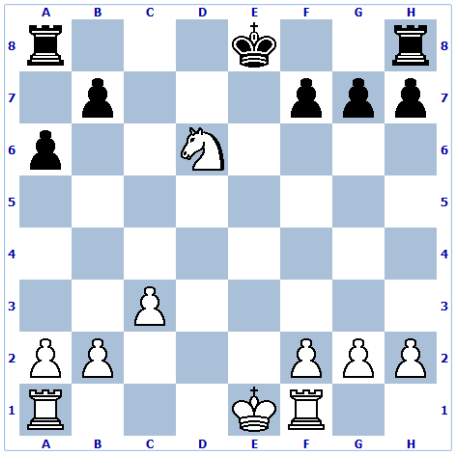

Ejercicio 10

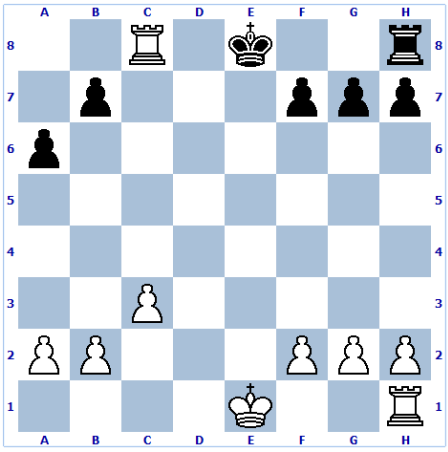

Ejercicio 11

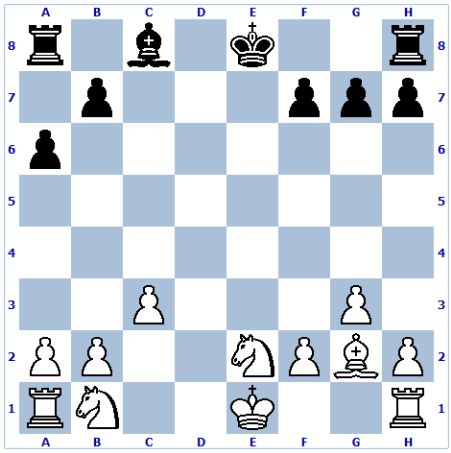

Ejercicio 12

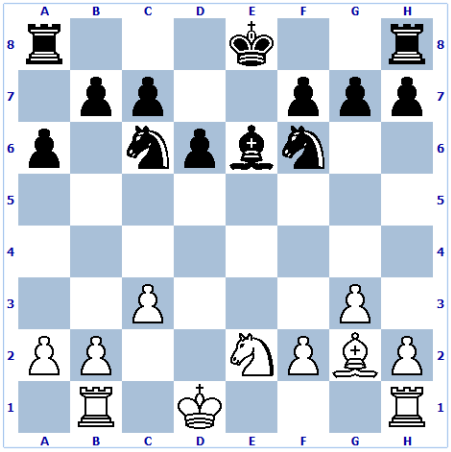