UNIDAD 01: NOMBRE DE LAS PIEZAS

1.- Rodear las piezas que te pide el maestro y decir cuántas hay década una.

Ejercicio 1

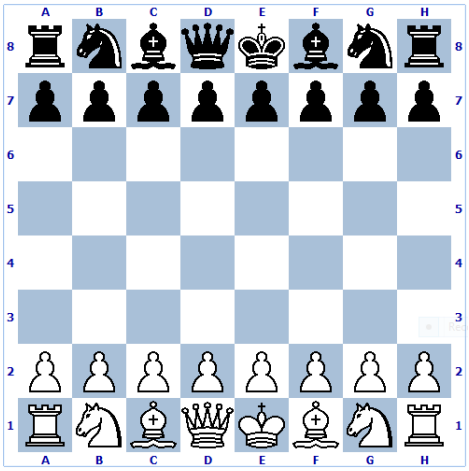

Ejercicio 2

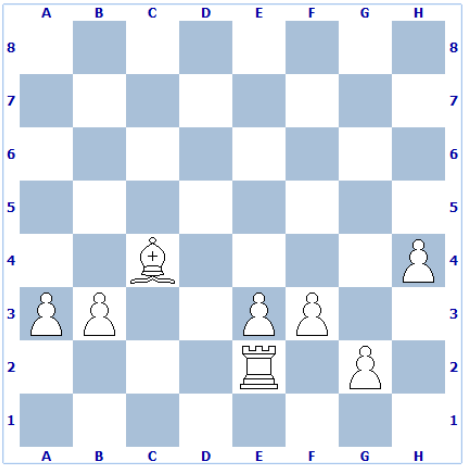

Ejercicio 3

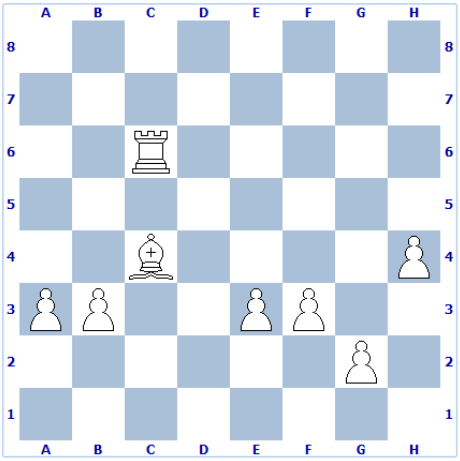

Ejercicio 4

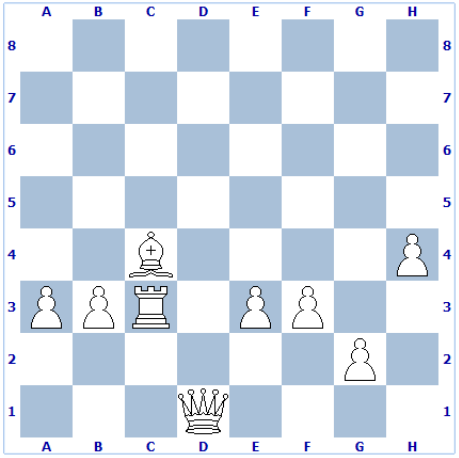

Ejercicio 5

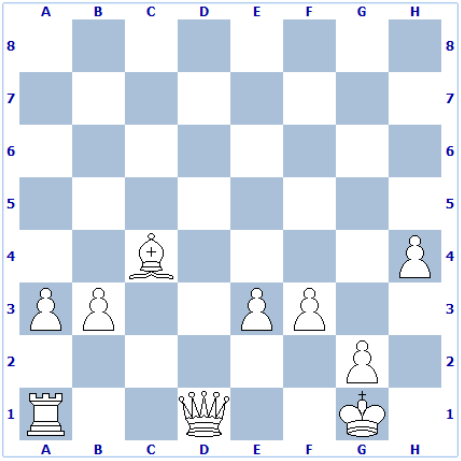

Ejercicio 6

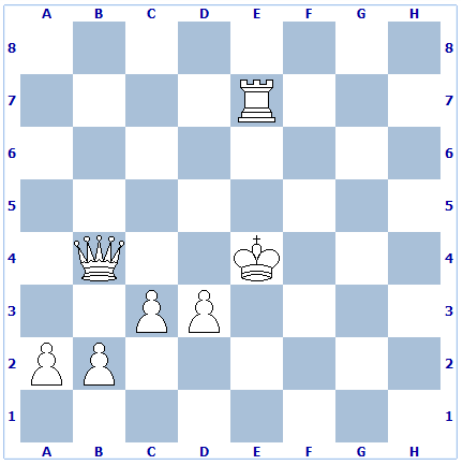

Ejercicio 7

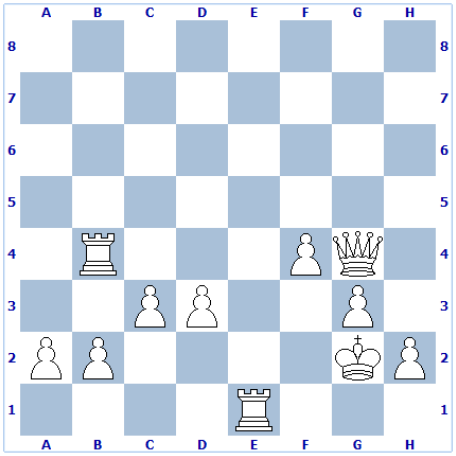

Ejercicio 8

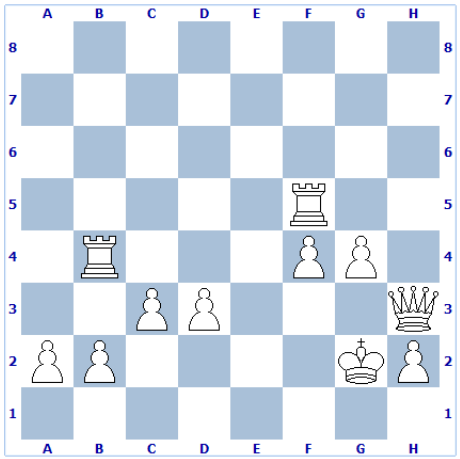

Ejercicio 9

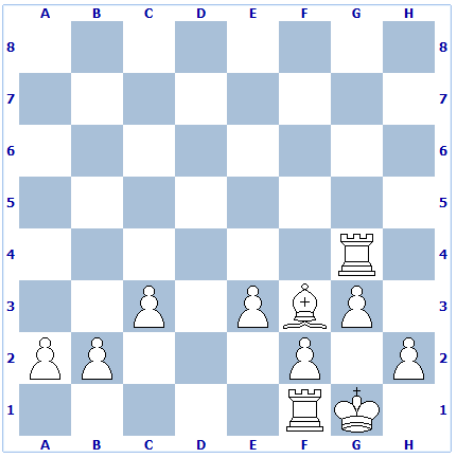

Ejercicio 10

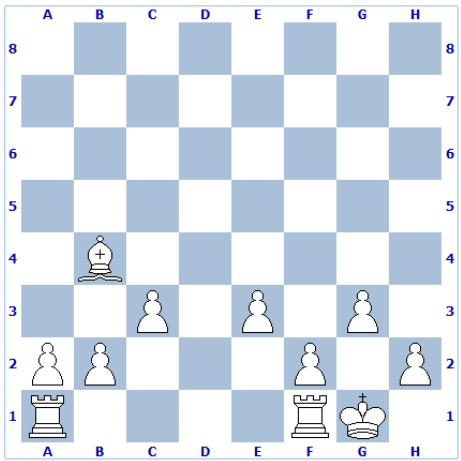

Ejercicio 11

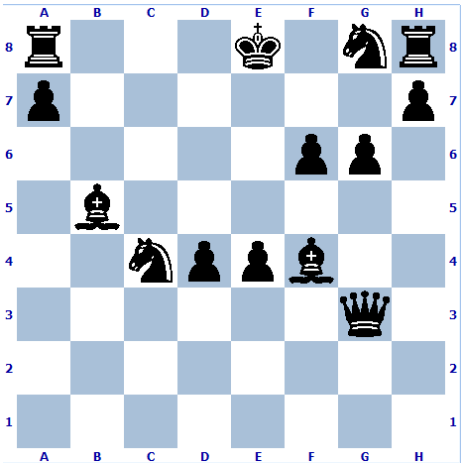

Ejercicio 12

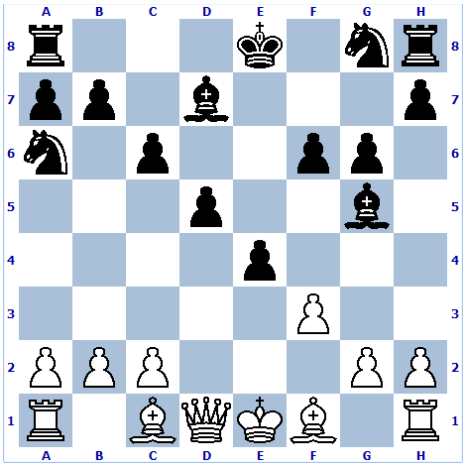

Ejercicio 13

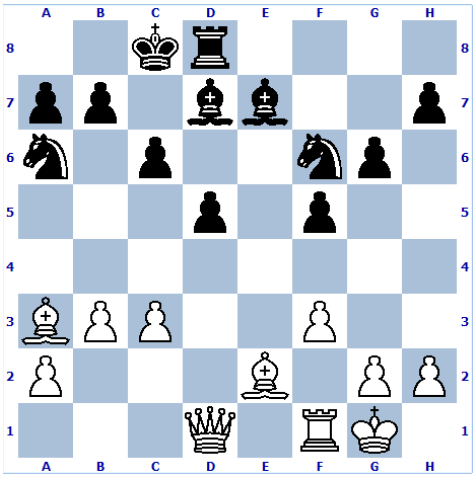

Ejercicio 14

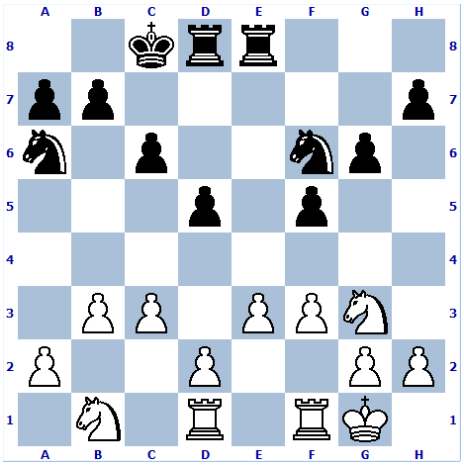